Estimating Distance (American) Name:

Determine which letter best represents the length / height.

Inch (in)	Foot (ft)	Yard (yd)	Mile (mi)
An inch is about the distance of the last joint of your finger.	A foot is 12 inches. The length of a ruler.	1 yard is the same as 3 feet. From the floor to a door knob is about 1 yard.	A mile is 5,280 feet. Most major roads are at least a mile long.

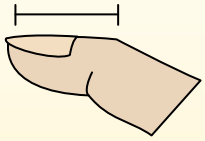
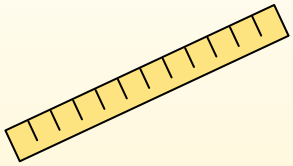
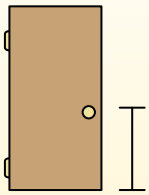
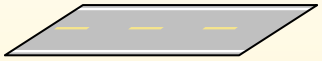

1)

DVD
A. 4 inches
B. 1 yard
C. 12 inches
D. 1 foot

2)

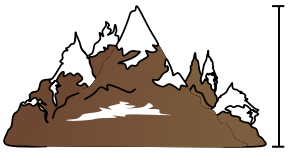

Mountain
A. 10 yards
B. 2 miles
C. 300 inches
D. 20 feet

3)

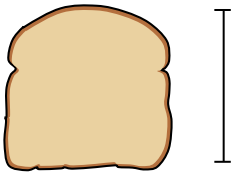

Slice of Bread
A. 4 feet
B. 2 yards
C. 4 inches
D. 10 inches

4)

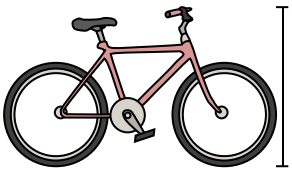

Bicycle
A. 3 yards
B. 10 inches
C. 3 inches
D. 1 yard

5)

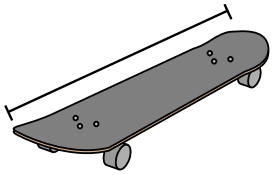

Skateboard
A. 30 inches
B. 1 inch
C. 2 yards
D. 12 inches

6)

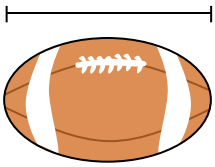

Football
A. 1 yard
B. 11 inches
C. 1 inch
D. 2 feet

7)

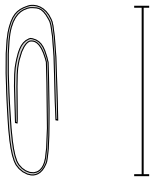

Paperclip
A. 1 inch
B. 2 feet
C. 1 foot
D. 4 inches

8)

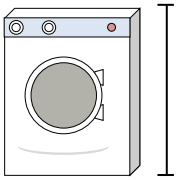

WashingMachine
A. 1 foot
B. 3 feet
C. 2 yards
D. 4 inches

9)

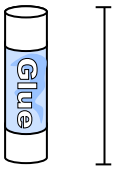

Glue Stick
A. 3 inches
B. 1 foot
C. 10 inches
D. 4 miles

Answers

1. _____
2. _____
3. _____
4. _____
5. _____
6. _____
7. _____
8. _____
9. _____

1-9	89	78	67	56	44	33	22	11	0

Estimating Distance (American) Name: **Answer Key**

Determine which letter best represents the length / height.

Inch (in)	Foot (ft)	Yard (yd)	Mile (mi)
An inch is about the distance of the last joint of your finger.	A foot is 12 inches. The length of a ruler.	1 yard is the same as 3 feet. From the floor to a door knob is about 1 yard.	A mile is 5,280 feet. Most major roads are at least a mile long.

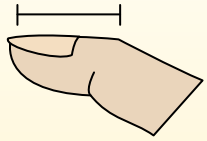
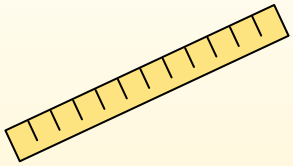
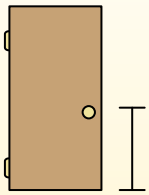
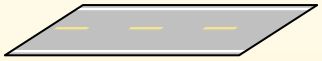

1)

DVD
A. 4 inches
B. 1 yard
C. 12 inches
D. 1 foot

2)

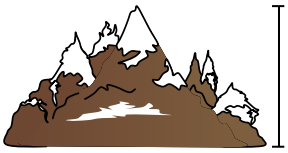

Mountain
A. 10 yards
B. 2 miles
C. 300 inches
D. 20 feet

3)

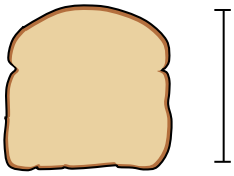

Slice of Bread
A. 4 feet
B. 2 yards
C. 4 inches
D. 10 inches

4)

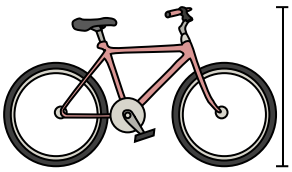

Bicycle
A. 3 yards
B. 10 inches
C. 3 inches
D. 1 yard

5)

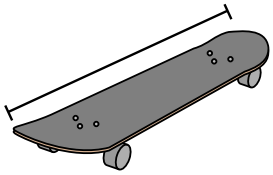

Skateboard
A. 30 inches
B. 1 inch
C. 2 yards
D. 12 inches

6)

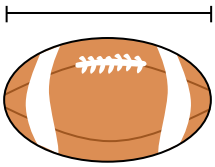

Football
A. 1 yard
B. 11 inches
C. 1 inch
D. 2 feet

7)

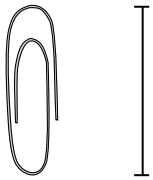

Paperclip
A. 1 inch
B. 2 feet
C. 1 foot
D. 4 inches

8)

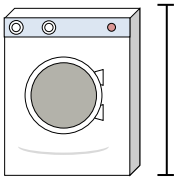

WashingMachine
A. 1 foot
B. 3 feet
C. 2 yards
D. 4 inches

9)

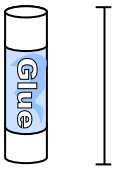

Glue Stick
A. 3 inches
B. 1 foot
C. 10 inches
D. 4 miles

Answers

1. A
2. B
3. C
4. D
5. A
6. B
7. A
8. B
9. A

1-9	89	78	67	56	44	33	22	11	0